Finding Surface Area with Nets Name _____

1.

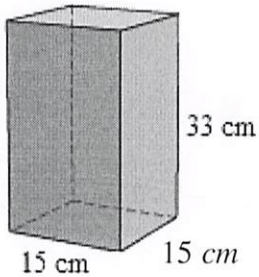

Find the Surface Area of the Rectangular Prism.

+ up Area of Each Side

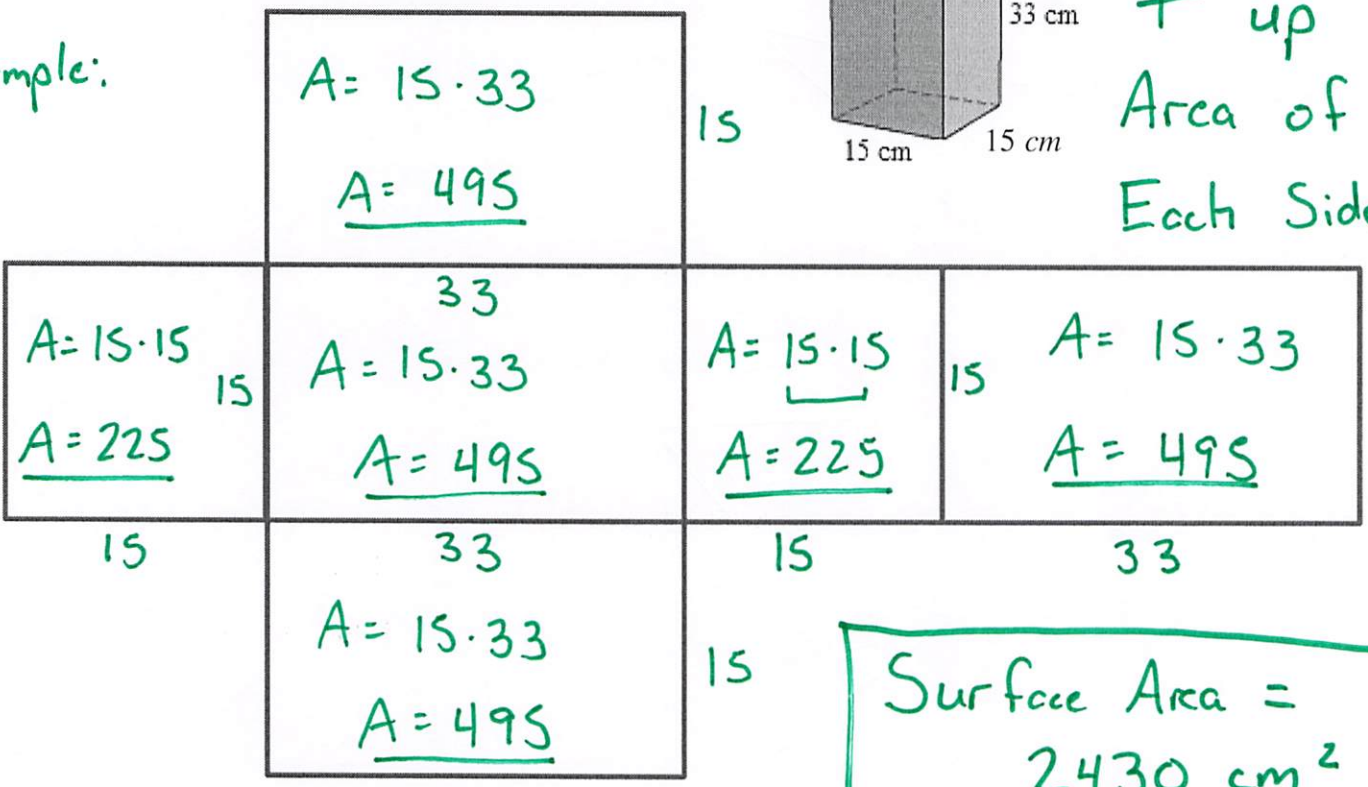

Example:

Surface Area = 2430 $cm^2$

2.

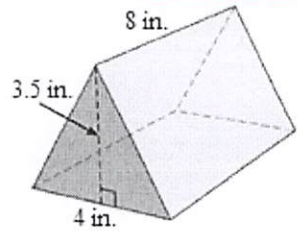

Find the Surface Area of the Triangular Prism.

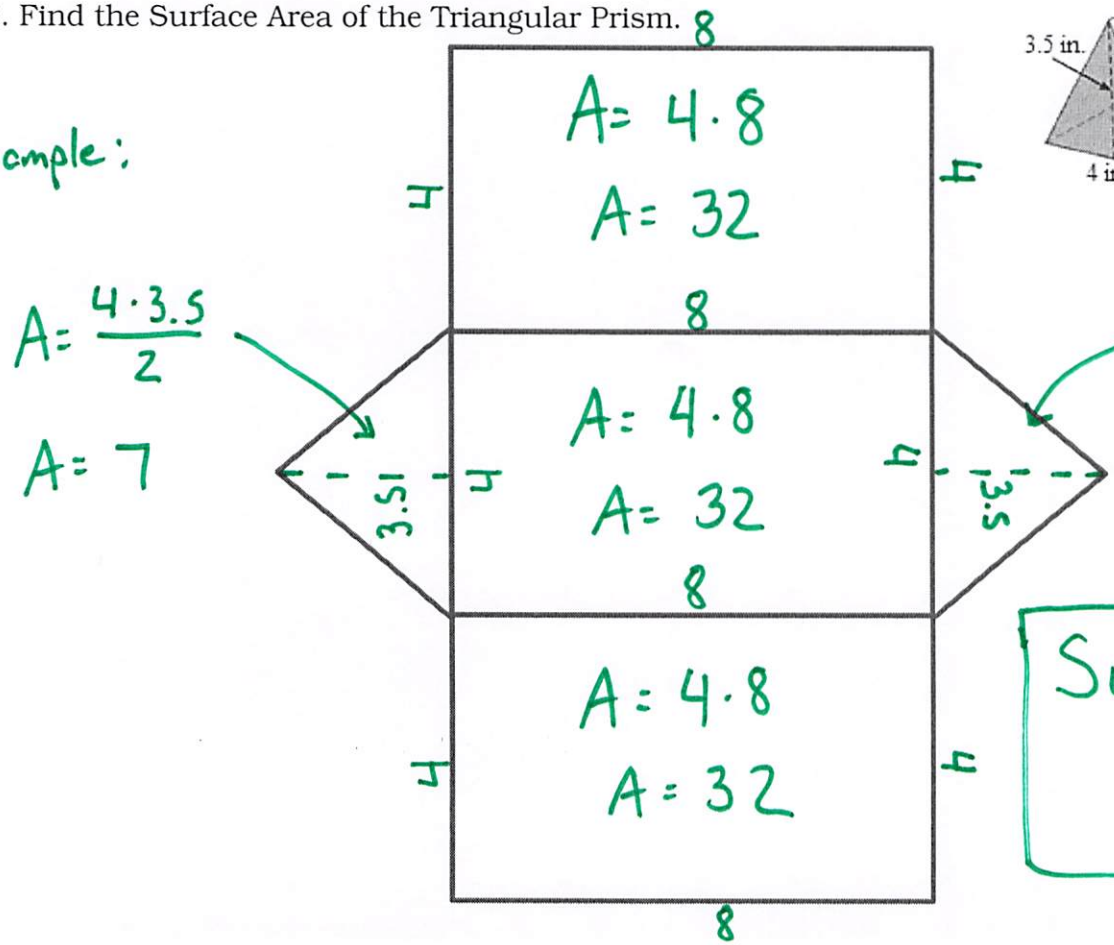

Example:

Surface Area = 110 $in.^2$

4.

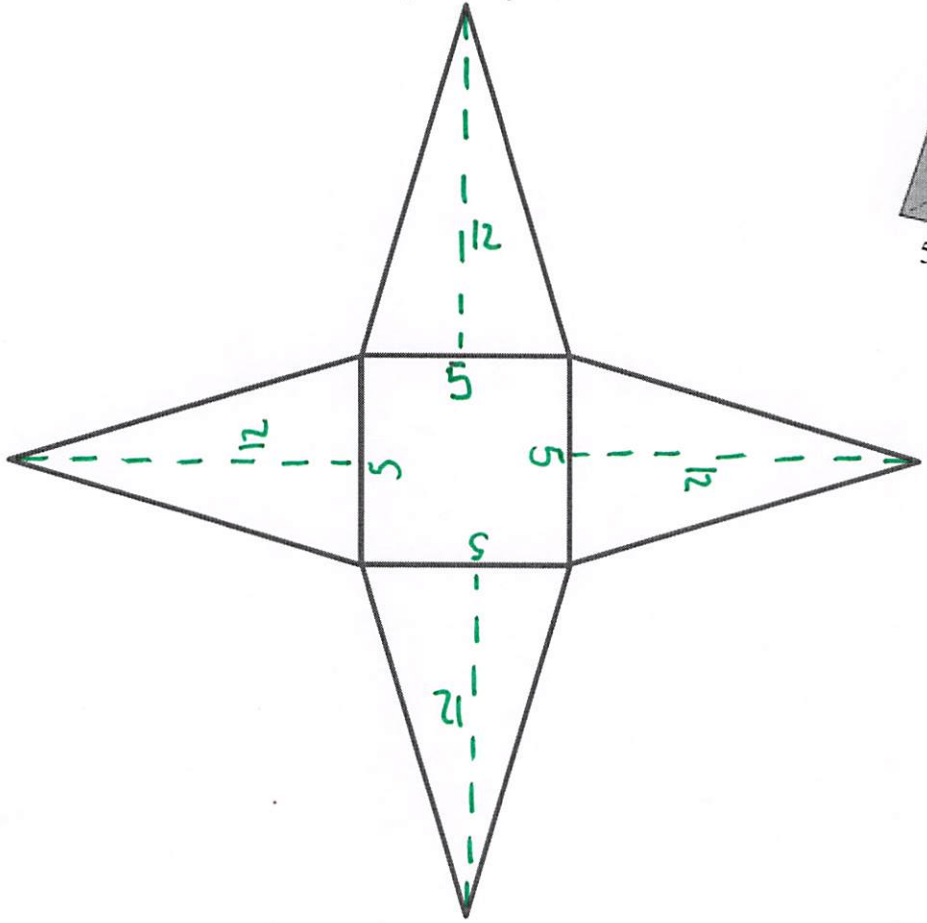

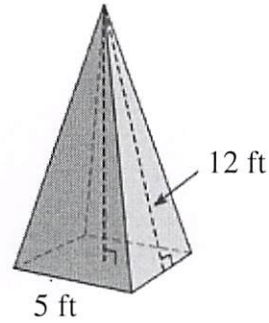

Find the Surface Area of the Square Pyramid.

3.

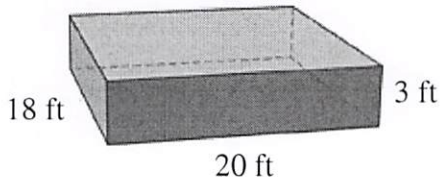

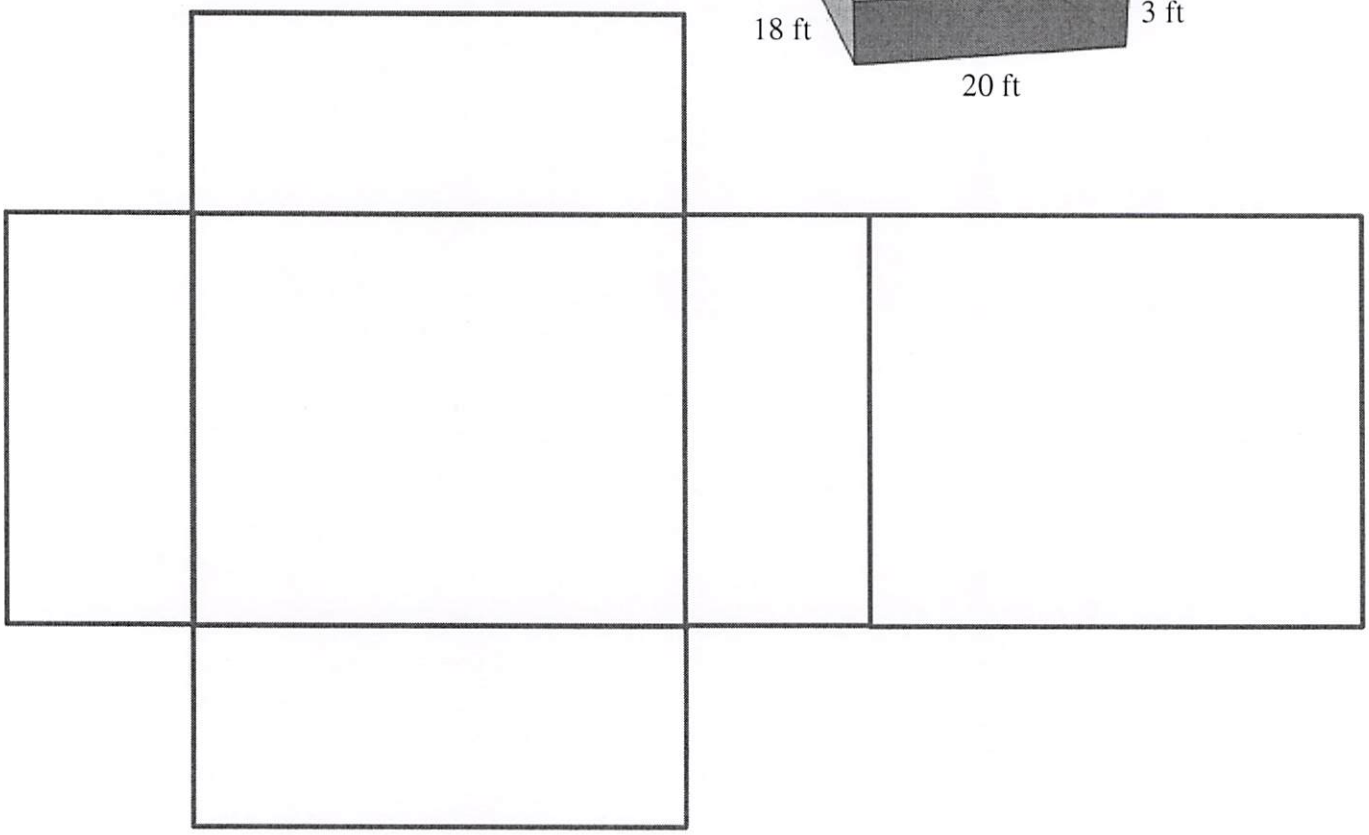

Find the Surface Area of the Rectangular Prism.

4.

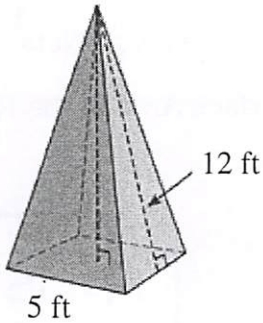

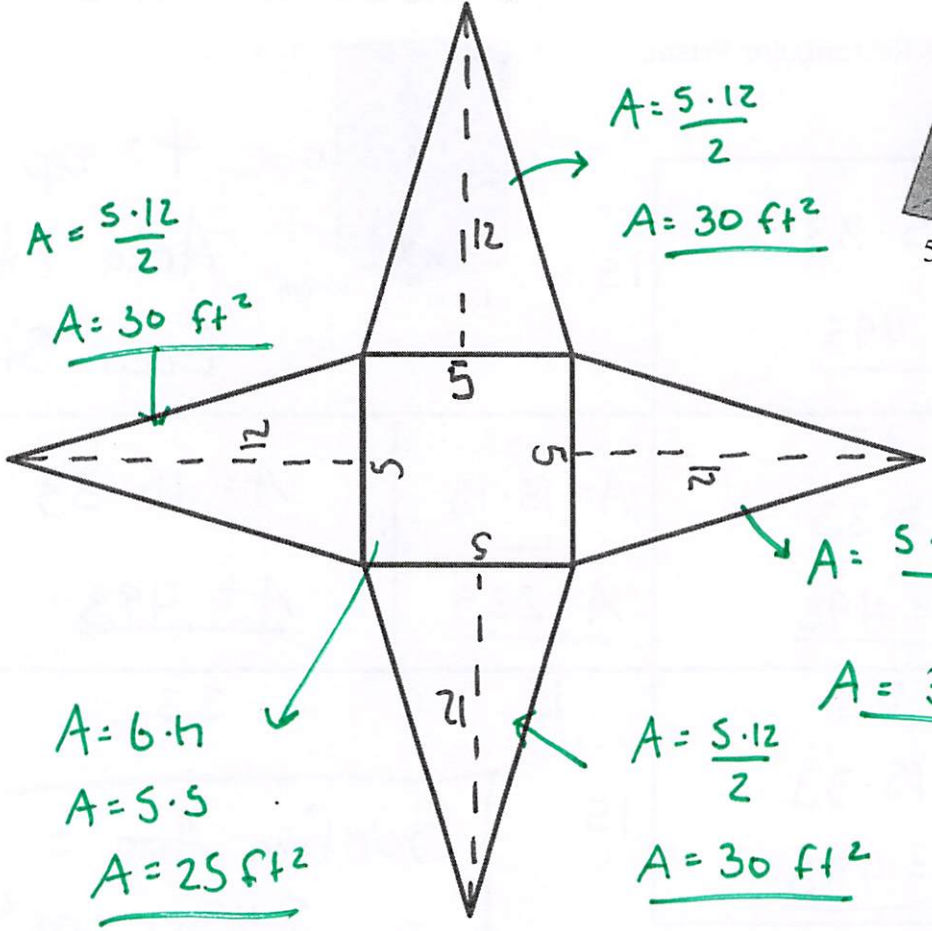

Find the Surface Area of the Square Pyramid.

$A = \frac{5 \cdot 12}{2}$

$A = 30\ ft^2$

$A = \frac{5 \cdot 12}{2}$

$A = 30\ ft^2$

$A = \frac{5 \cdot 12}{2}$

$A = 30\ ft^2$

$A = \frac{5 \cdot 12}{2}$

$A = 30\ ft^2$

$A = 6 \cdot 4$

$A = 5 \cdot 5$

$A = 25\ ft^2$

Total Surface Area = $145\ ft^2$

3.

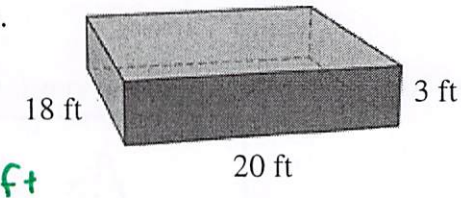

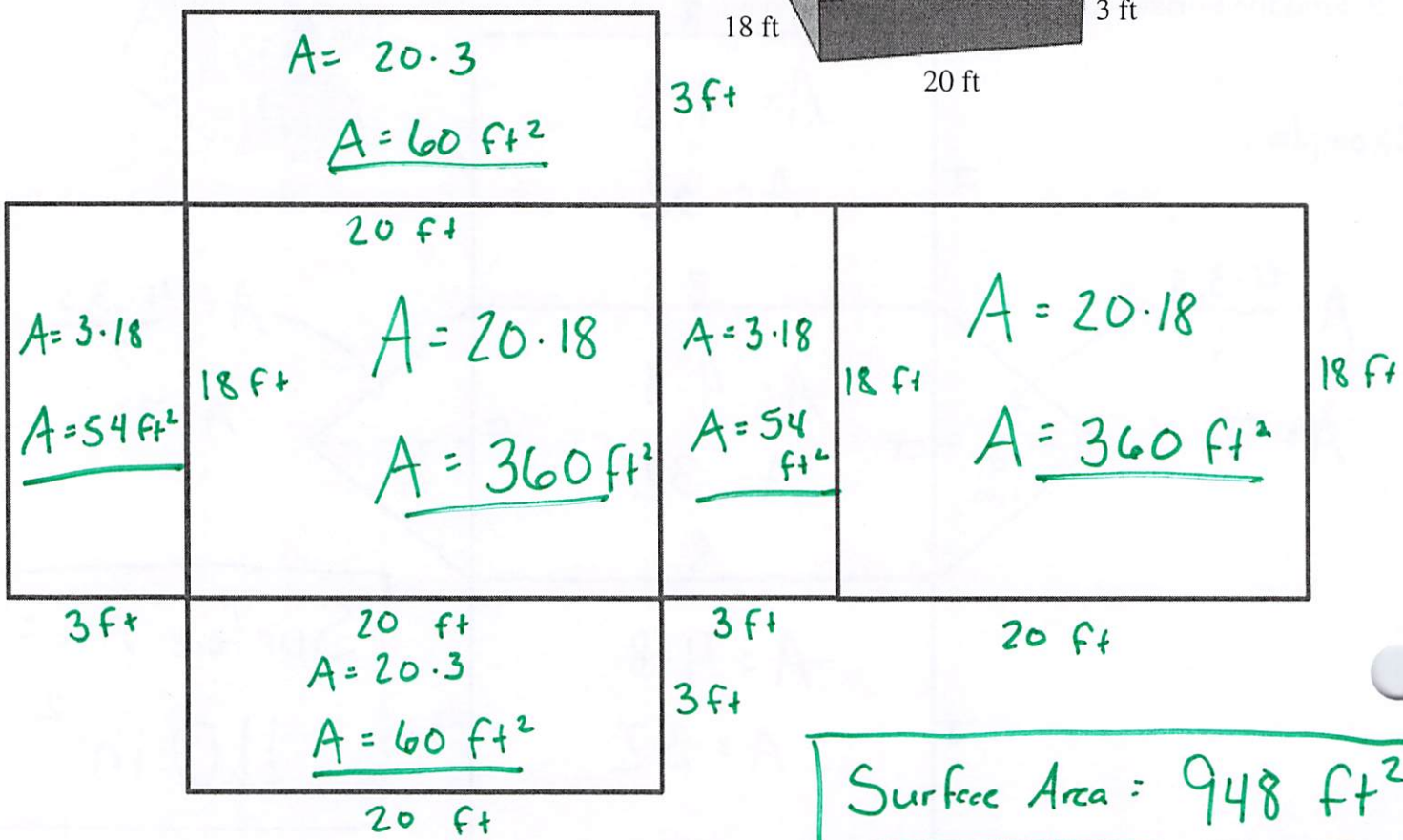

Find the Surface Area of the Rectangular Prism.

$A = 20 \cdot 3$

$A = 60\ ft^2$

$A = 3 \cdot 18$

$A = 54\ ft^2$

$A = 20 \cdot 18$

$A = 360\ ft^2$

$A = 3 \cdot 18$

$A = 54\ ft^2$

$A = 20 \cdot 18$

$A = 360\ ft^2$

$A = 20 \cdot 3$

$A = 60\ ft^2$

Surface Area = $948\ ft^2$